Dodawanie i odejmowanie
w zakresie 0 - 10

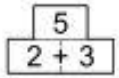

Uzupełnij piramidę według wzoru.

Imię:

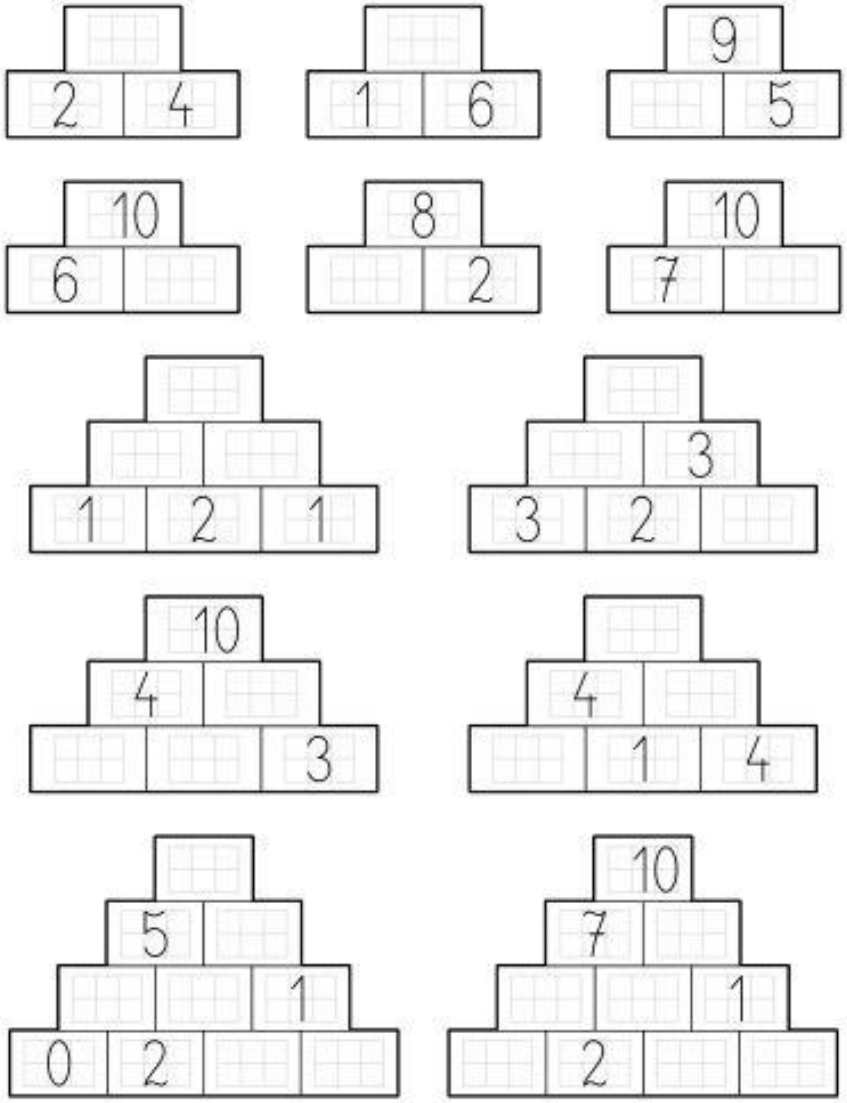

© Wszelkie prawa zastrzeżone
All rights reserved

BystreDziecko.pl

Mathematik 1.Klasse

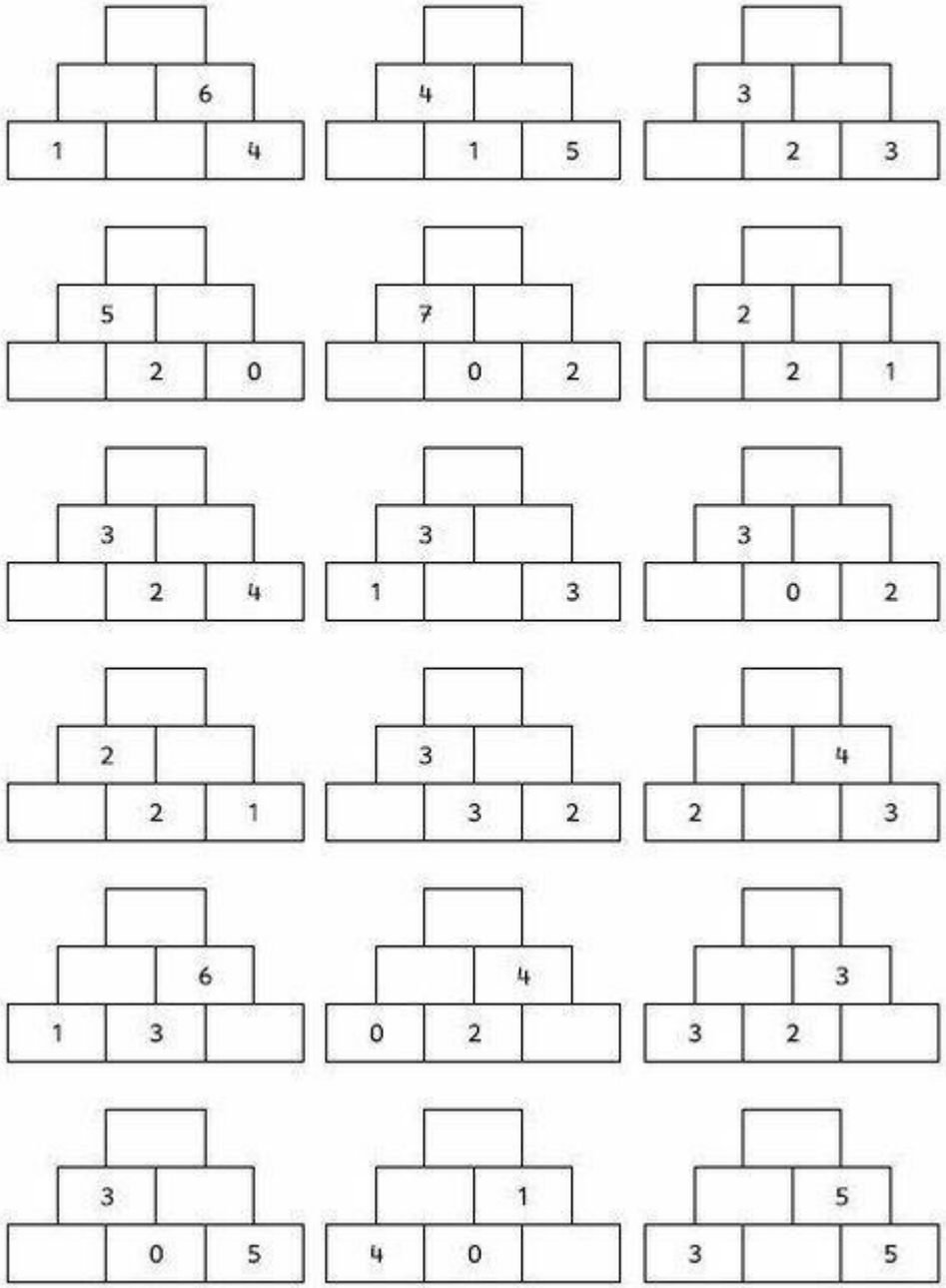