Name: _____ Date: _____

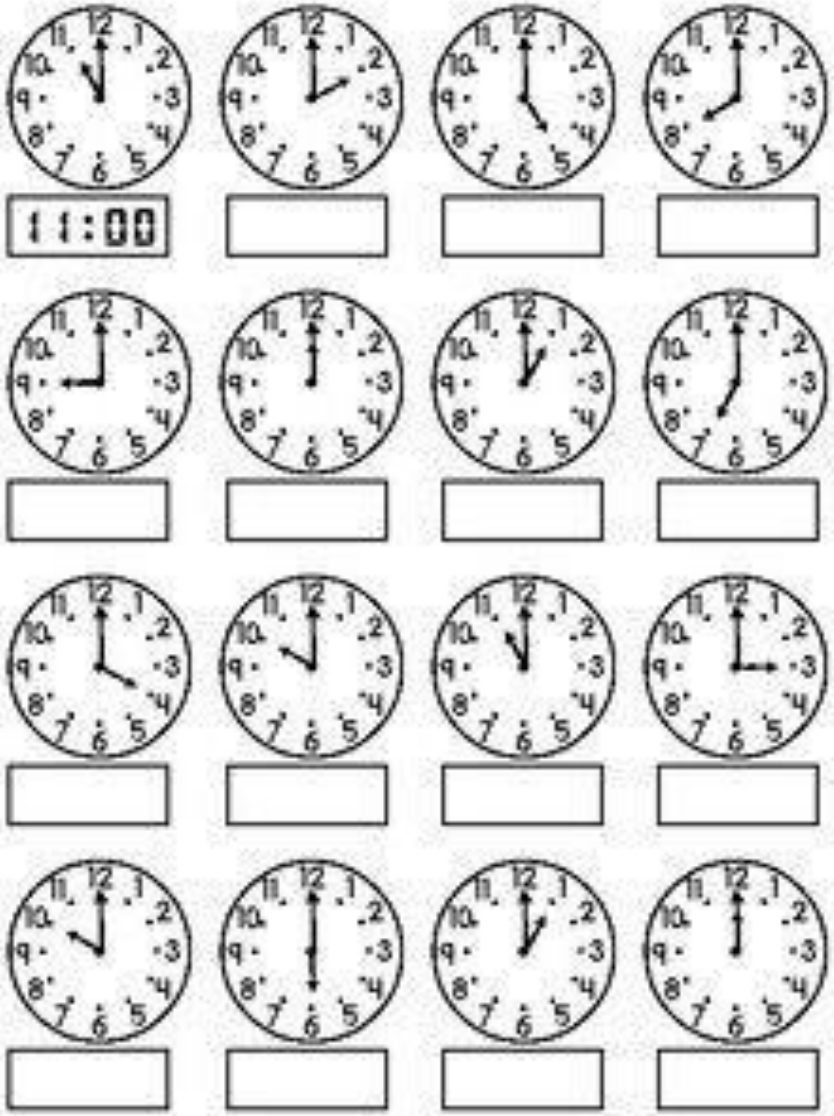

Write the time below the clock. (Hour)

Name: _____ Date: _____

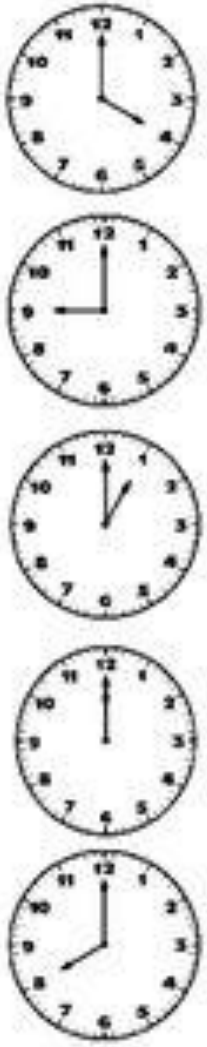

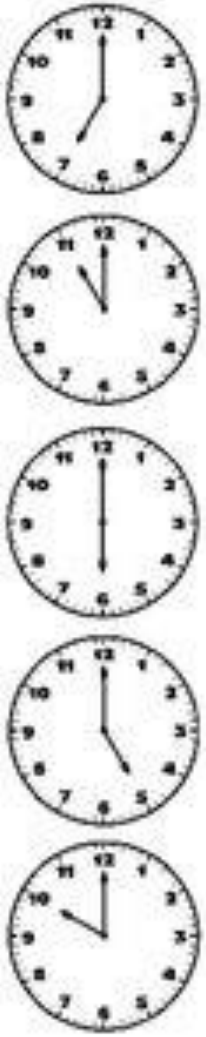

Directions: Draw lines to match the analog clocks to the digital time.

Telling Time to the Hour

1:00
12:00
4:00
8:00
11:00
7:00
9:00
6:00
10:00
5:00